Prénom :

Date

Calcul	Addition de deux nombres en ligne.

0 1 2 3 4 5 6 7 8 9

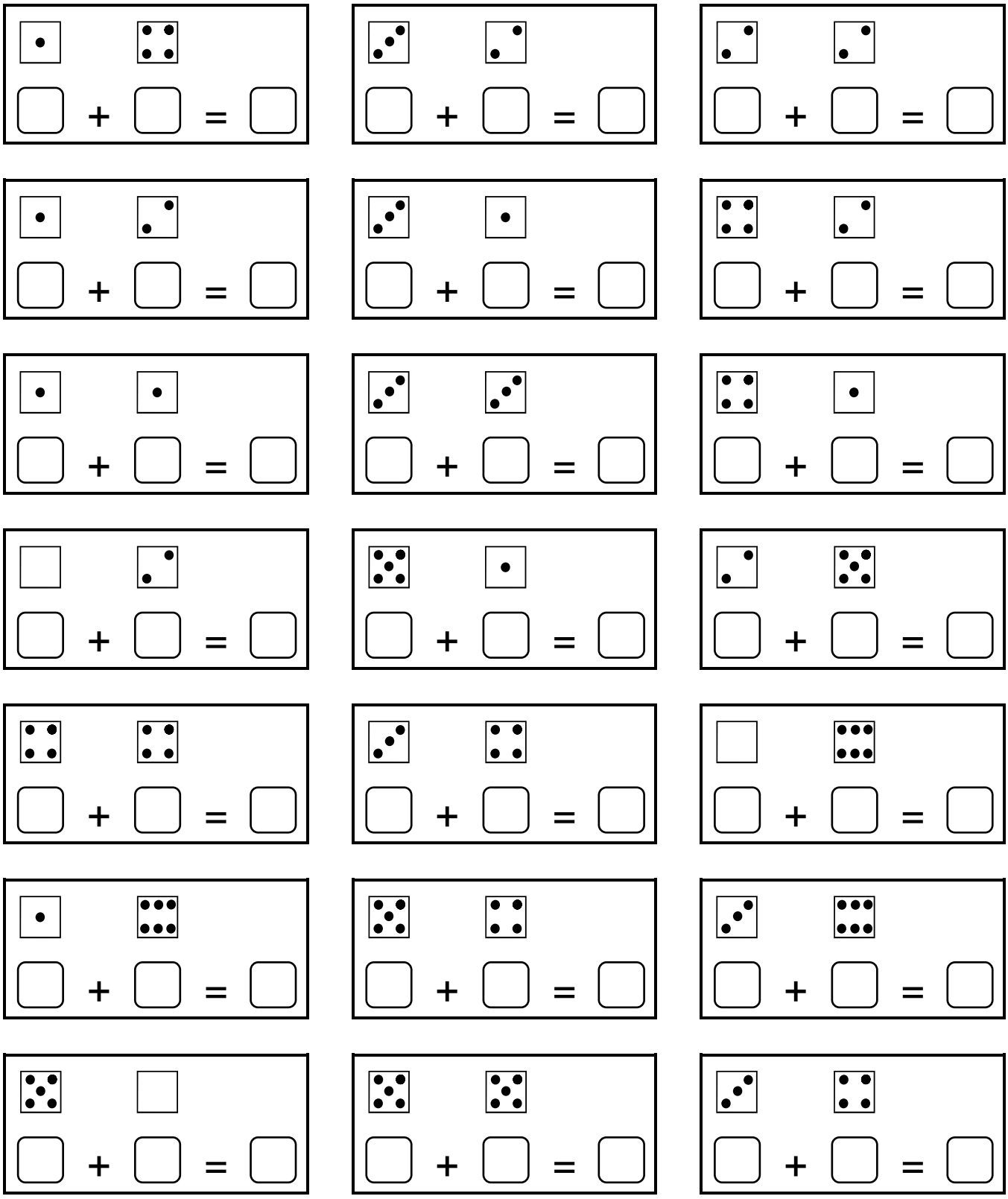

Complète et calcule les additions.

Reproduction interdite hors du cadre de la classe

© Les coccinelles

Prénom : _____ Date : _____

Repérage dans l'espace : les labyrinthes

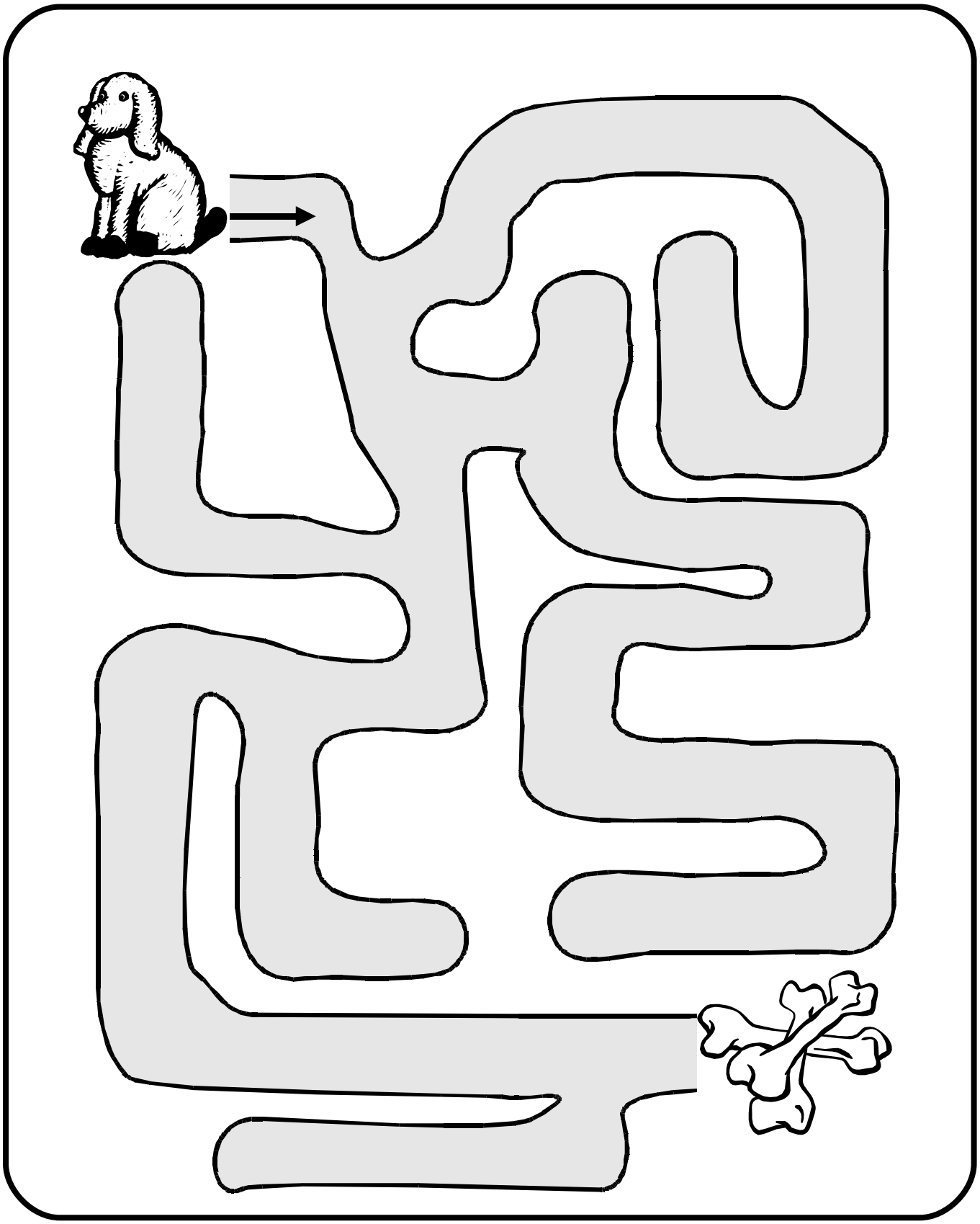

Trace le chemin que doit prendre le chien pour retrouver les os.

http://lescoccinelles.free.fr